NAME _____ DATE _____

ADDITION SENTENCES

Applying commutative laws to know the basic knowledge.

1)

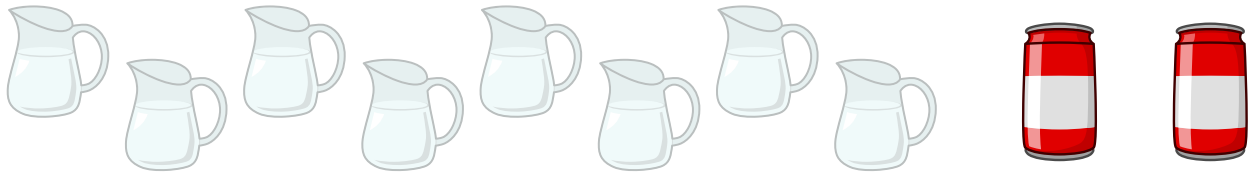

a) Write at least two different sentences in addition using 8, 2 and 10 that describe the picture.

___ + 2 = 10	2 + ___ = 10

b)

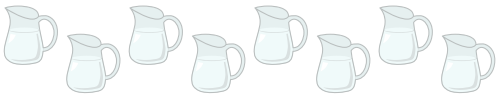

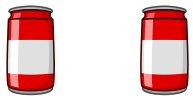

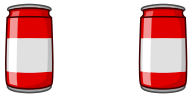

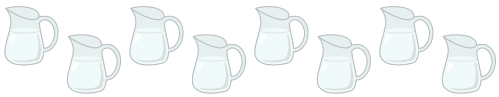

How are these number sentences the same? Explain using pictures and numbers.

8

+

2

= ____

2

+

8

= ____

2)

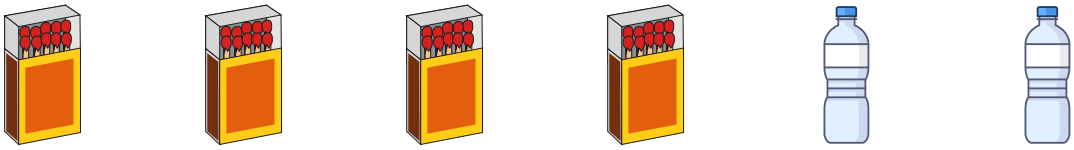

a) Write at least two different sentences in addition using 4, 2 and 6 that describe the picture.

4 + ___ = 6	2 + ___ = 6

b)

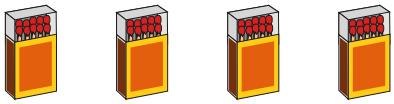

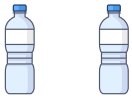

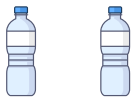

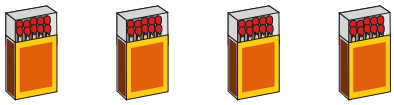

How are these number sentences the same? Explain using pictures and numbers.

4

+

2

= ___

2

+

4

= ___

edubuzzkids.com © 2013. All Rights Reserved.